Being a Hero or Heroine

Q1.

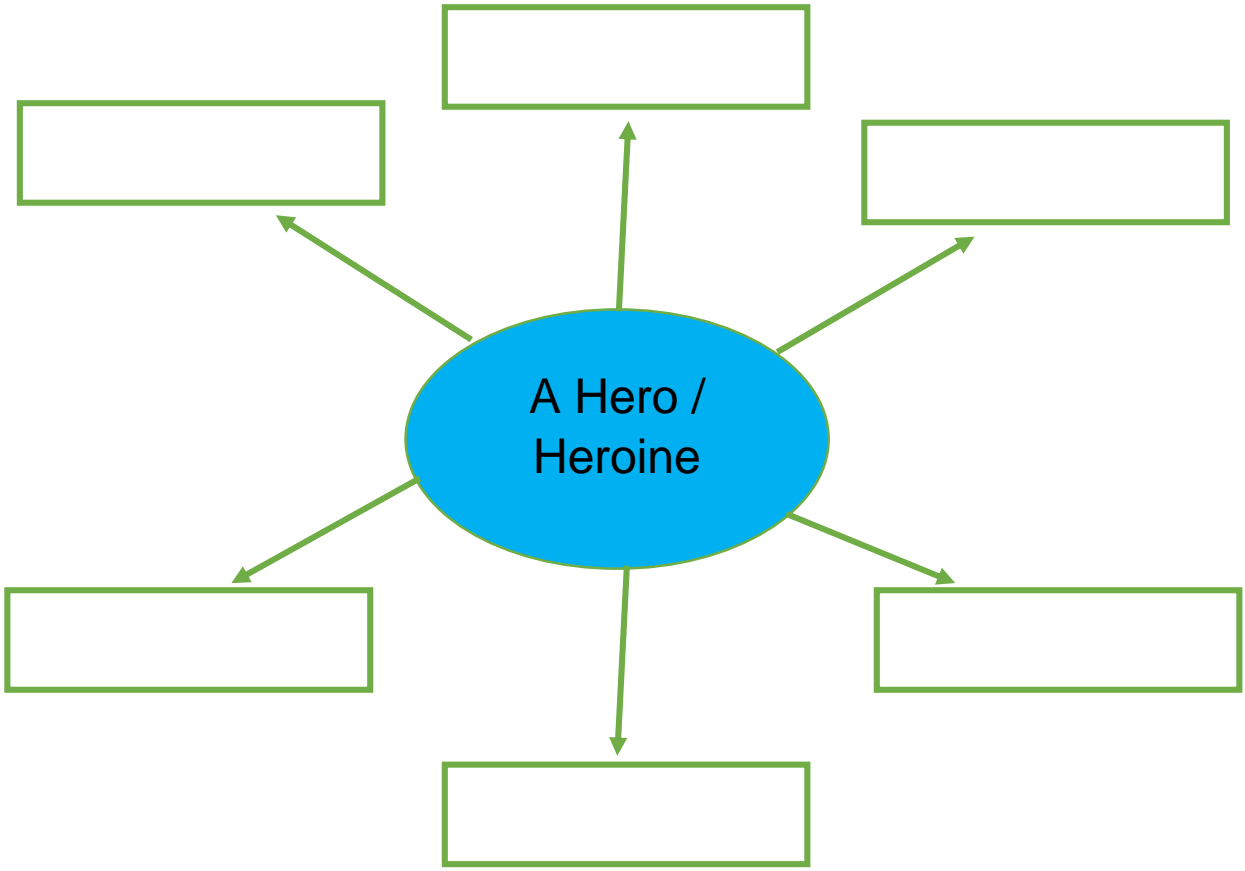

What qualities do you think would make a person heroic?

Abdul Sattar Edhi

Q2. Fill in the blanks.

1. A distinguished _____.
2. He provided _____ _____ and _____ to thousands of destitute people and orphans.
3. His _____ is the largest in the world.

Nelson Mandela

1. He was a heroic _____ and a former president of _____.
2. He was jailed for _____ years because he was demanding _____ and _____ for lack population.
3. He succeeded in putting an end to _____ (an unjust system).

Hakim Mohammad Saeed

Complete the following.

1. Hakim Mohammad Saeed was born in _____ in _____. His father was a renowned _____ in India who opened _____ in Delhi in _____.
2. Hakim Saeed graduated from _____ in Delhi in _____.

3. In _____ he laid the foundation of _____ in a small room in Karachi.
4. He published a popular children's magazine called _____.
5. He provided free _____ to poor people. He treated about _____ patients free of charge. He promoted the education of Eastern medicine known as _____. He established _____ (the City of wisdom / Knowledge) in Karachi, to promote _____ in Pakistan.

Q3. Write any three qualities of Hakim Mohammad Saeed.

_____

_____

_____

_____

The Rights and Responsibilities of a Citizen

I. Fill in the blanks.

1. A _____ has the legal right to belong to a particular country.
2. One becomes the citizen of a country either by _____ or _____.
3. Every person who is a citizen of Pakistan has his/her own _____.

4. Citizens can get justice through the _____.
5. Citizens also have rights and _____ along with citizenship.
6. All individuals should pay taxes on time because the money is used to pay for _____ that majority of people cannot possibly purchase such as using _____, _____, _____ and _____.

II. List down the responsibilities and rights of a citizen.

Rights	Responsibilities

The Earth and the Environment (Our Country and the World)

I. Fill in the blanks.

a) _____ lies to the south of Pakistan.

b) _____ lies to the west of Pakistan.

c) The capital of Balochistan is _____.

d) Karachi is the capital city of _____ province.

e) There are _____ countries in the world.

f) _____ is the largest continent of the world.

g) The two seaports of Pakistan are _____ and _____ in international trade.

h) The famous and ancient Silk Route between _____ and _____ passes across the mountains in the north of the country.

i) Pakistan lies in the _____ part of Asia.

II.

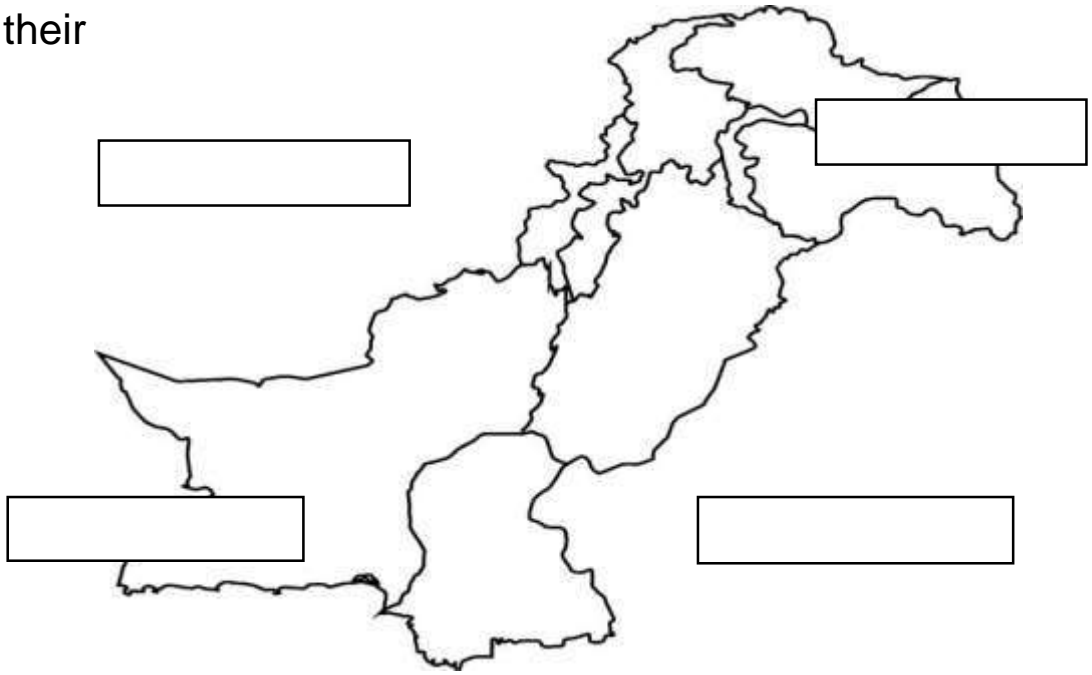

Write down the names of Pakistan's neighbouring countries in their

iii.

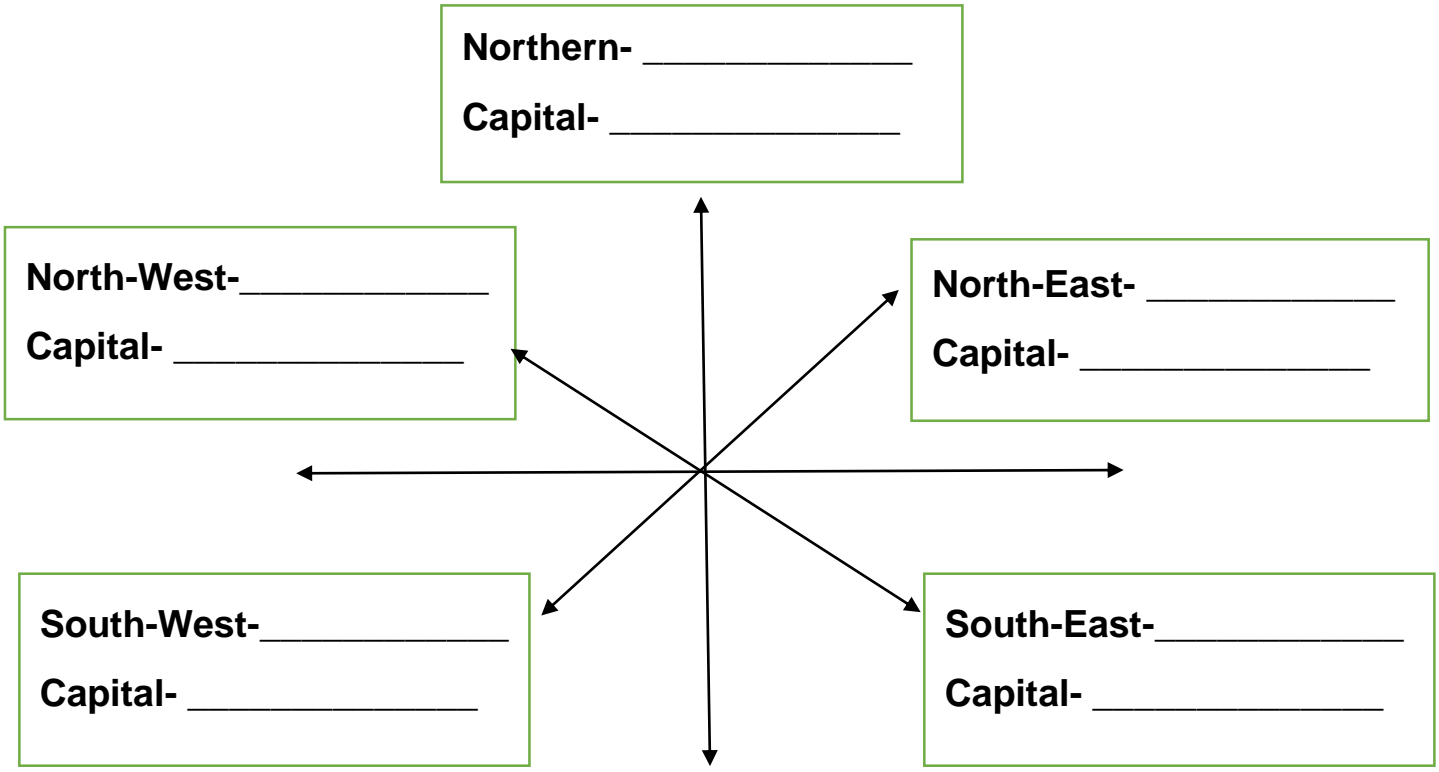

Write down names of all the Provinces of Pakistan and their respective capital in the correct locations:

The Physical Features of Pakistan and their Importance

I. Fill in the blanks

Khyber Pakhtunkhwa:

a) _____ and _____ are mostly mountainous.

b) The important passes in this region are _____ pass (linking Pakistan to China) and the _____ Pass (linking South Asia to Central Asia).

c) KPK has the highest share of total _____ forest area of Pakistan.

d) Rivers that flow through KPK include _____, _____, _____, _____, _____, _____ and _____,

Balochisten:

a) Balochistan is the _____ province of Pakistan with respect to area.

b) It occupies _____ percent of the total area of Pakistan.

c) The Bolan Pass is linked between _____ and _____.

d) The coastal area is also known as _____ coast, is 500 km long.

e) _____ is the highest peak of Balochistan.

f) The _____ and _____ mountain ranges are located in Balochistan province.

g) Balochistan is famous for its _____ orchards.

h) The only plain in the province is the _____ Plain.

Punjab:

a) The _____ plateau lies in Punjab.

b) Largest river of Pakistan is the _____.

c) In the south-eastern part of the province there is a dry, sandy desert known as _____.

d) River Indus and its tributaries flows through the province of _____.

Sindh

a) Sindh has the _____ Mountains which merge into low hill ranges of the Kohistan area.

b) The seventh largest delta in the world is _____.

c) The _____ desert is located in _____ part of Sindh. Most of the area is _____ and has sand dunes from ____ to _____ m high.

II. Write whether the following statements are true or false.

a) Mangrove swamps are the breeding and feeding grounds for fish. ( )

b) The Thar desert is located in the southern part of the Sindh. ( )

c) The land of Punjab is very fertile. ( )

III.

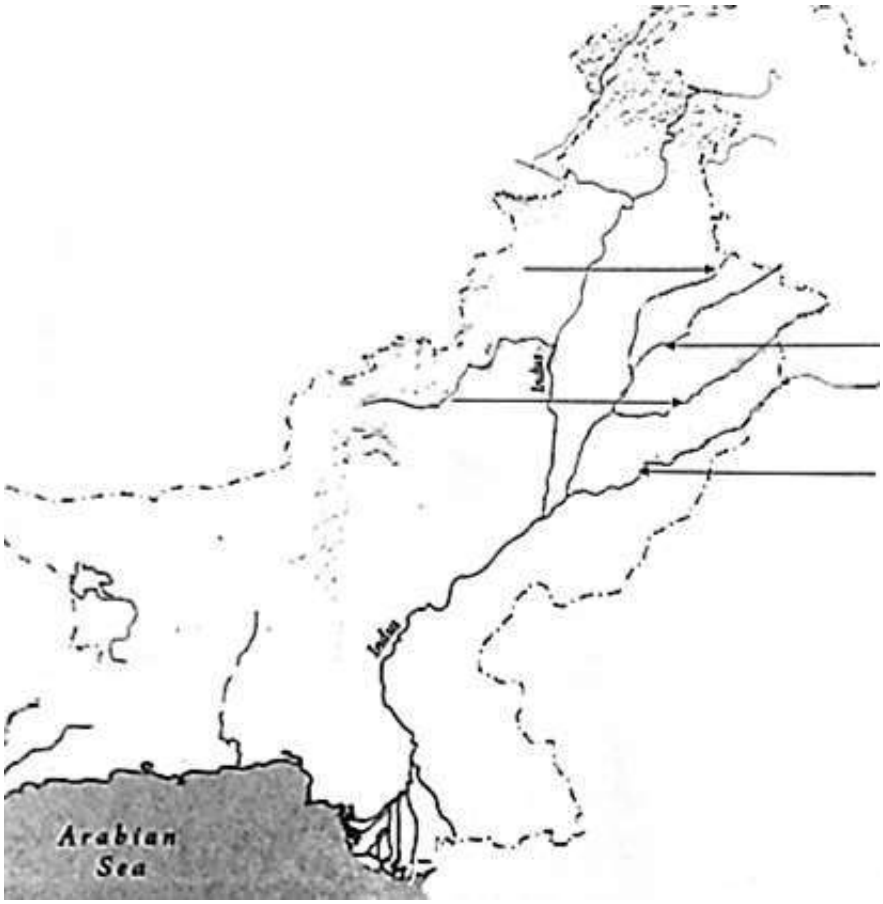

Label tributaries of River Indus.

Population

I. Define the following terms.

a) Population

_____

_____

b) Migration

_____

_____

II. What is meant by Census?

_____

_____

Facts of census:

- _____
- _____
- _____
- _____
- _____

The Land and People of Pakistan

Fill in the blanks.

- Pakistan is blessed with many types of _____.

Mountainous Northern Region	**Plateau**
• Because of the difficult terrain many villages cannot be reached by _____ roads. • People cut down trees to use wood as _____. • They engage in _____ and raise _____. • Mountains are a popular _____ attraction.	_____ _____ • There is very little _____ in plateau area. • Plateaus are rich in _____ such as limestone, marble, _____ and _____. • People are employed in the _____ _____ and mining sector.
The Indus Plain • It provides Pakistan with the best _____ land, well irrigated by a network of _____. • _____ use an effective tube well system. • Cities like Gujrawala, Sialkot and Faisalabad are large hub of manufacturing including _____, _____, _____ and _____.	**Desert** _____ _____ _____ • Water is _____ so there is very little agriculture. • Others are engaged in cottage industries such as _____, _____ and _____.

Coastal Area	**Delta**
• Many people living near coastal area are engaged in the _____ business. • Fruits such as _____, _____, _____ are grown. • The main city on the cost is _____. • Two ports are _____ and _____.	_____ _____ _____ • Larger part of the Indus Delta is very _____ so many people are engaged in _____. • People earn a living by catching _____ such as _____, _____ and crabs that breed in the _____ forests.

Q1.

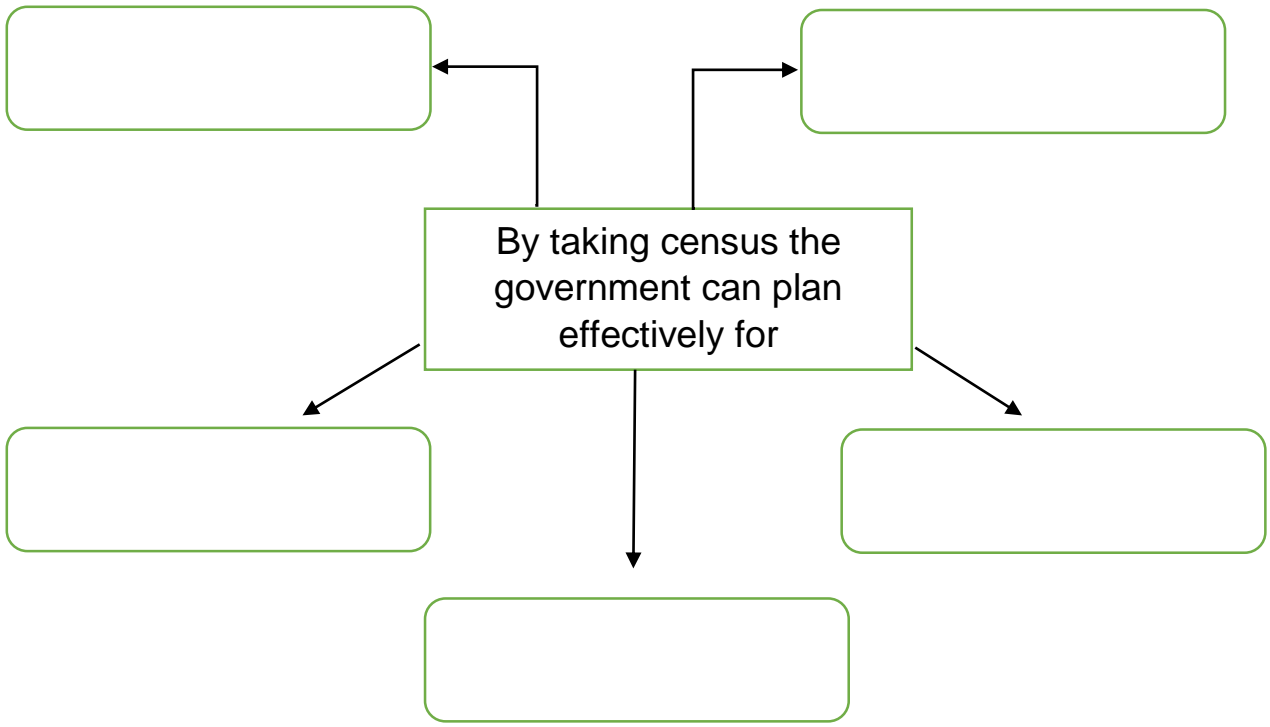

Complete the following web diagram.

Q2. Match the following statement and write the correct number in front of it.

	Word		Meaning
1.	Salinity		A relatively large body of water surrounded by land
2.	Waterlogging		Huge amounts of salt remain in the salt, making the land saline and infertile
3.	Lake		Water from canals seeps into and collects in the surrounding soils.
4.	Coastline		Land bordering the sea or an ocean

Q3. Mention the manufacturing goods in different cities of Indus Plain?

- _____
- _____
- _____
- _____

Q4. Name the network that has worked in the fields of education and healthcare in Gilgit Biltistan.

_____

Q5. How does an altered landform affect lifestyles? Give an example.

_____

_____

Q6. What lies on the foothills of Karakoram Mountains?

_____

Our Past and Our Present Long Long Ago

Q1. Define the following terms.

- BC

  _____

  _____

- AD

  _____

  _____

- AH

  _____

  _____

- Prehistoric age

  _____

  _____

- Archaeologists

  _____

  _____

Q2. Fill in the blanks.

1. The Earth is _____ of years old.
2. Early man was a _____ and moved from one place to another in search of food.
3. _____ are people who study the past.
4. People in the _____ learned to make the fire.
5. Archaeologists divided early history of humans into different _____ and _____ age.