Shapes

Grade 1

1. How many sides does each shape have?

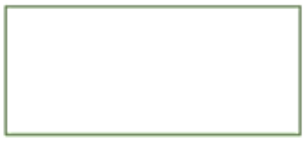

_____

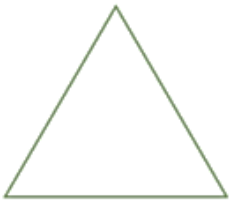

_____

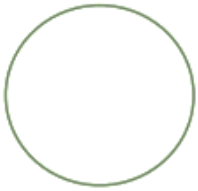

_____

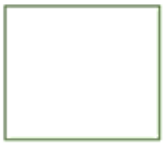

_____

2. Tick the right box for each shape.

S.No	Shapes	4 sides	Curved	3 corners
1.	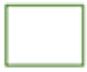			
2.	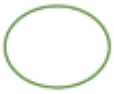			
3.	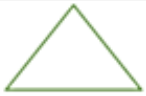			
4.	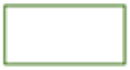			

3.

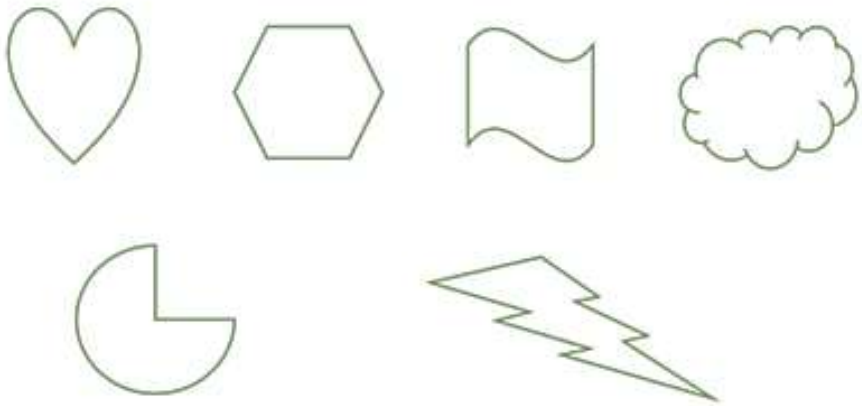

Colour the shapes that have both curved and straight sides.

4.

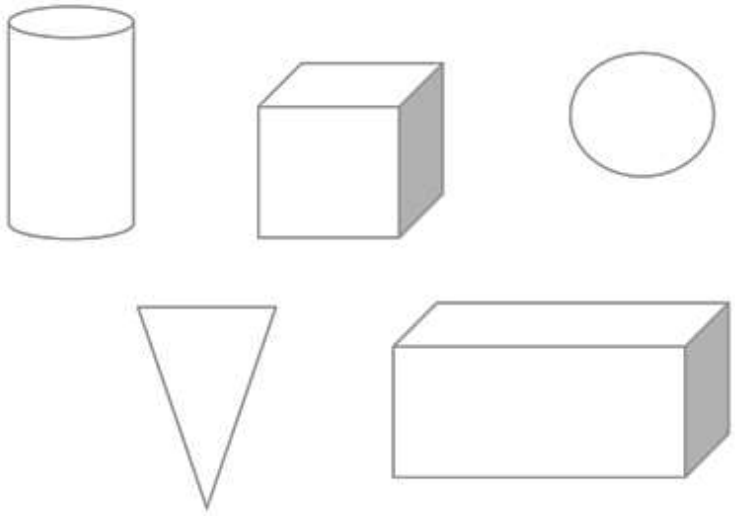

Colour the shapes with 6 flat faces.

5.

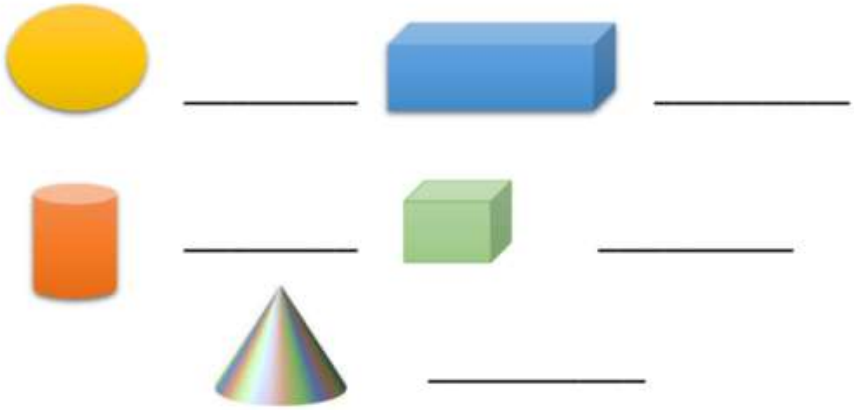

Match each shape to its name.

Cuboid **Sphere** **Cube** **Cylinder** **Cone**

6.

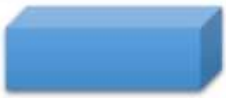

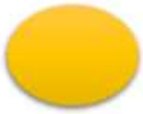

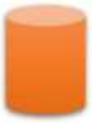

Match each picture to the number of faces and the description.

3 Faces

Curved

2 Faces

6 Faces the Same

Flat

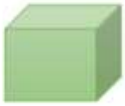

6 Faces

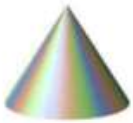

1 Face

Flat and Curved

7.

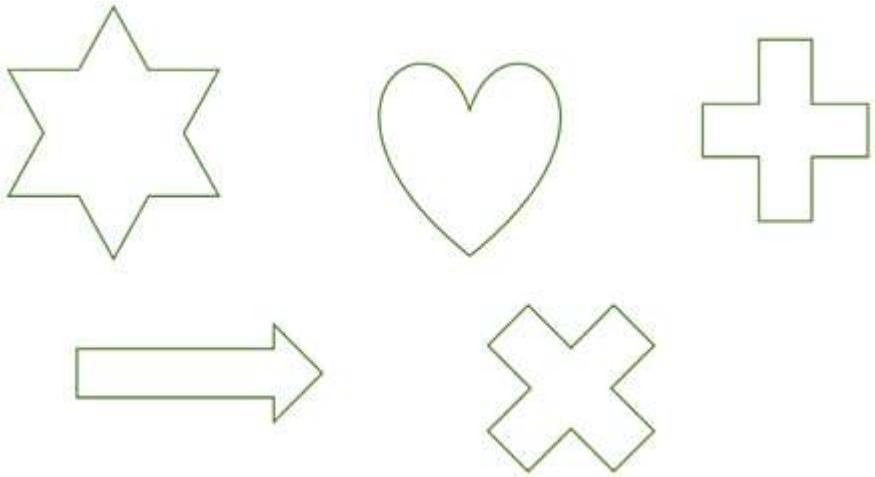

Draw lines of symmetry.

8.

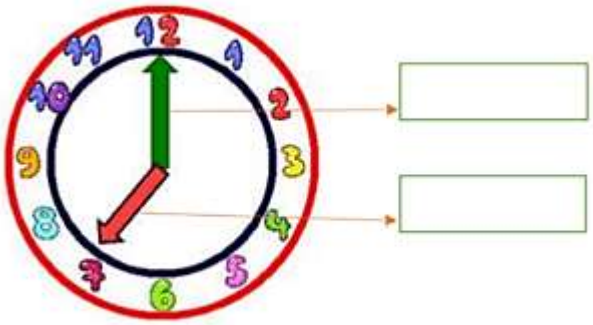

Label the clock.

Minute Hand	Hour Hand

9.

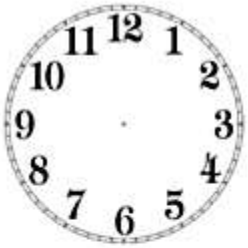

Draw the hour hand on each clock.

4:00

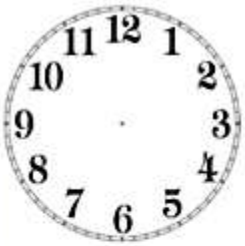

6:00

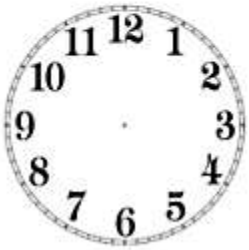

11:00

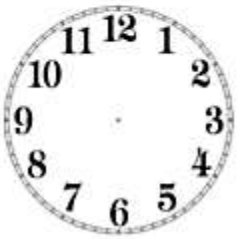

7:00

10. Show the times on the clocks.

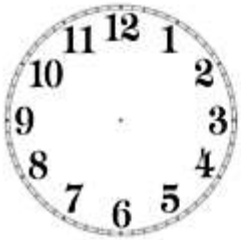

12 o' clock

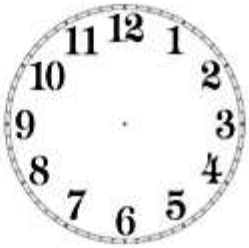

5 0'clock

11. Write the time of the clock.

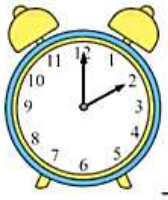

_____

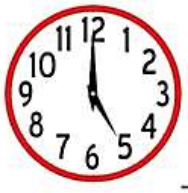

_____

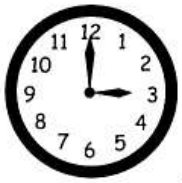

_____

12. A swimming starts at 5 o'clock and is 3 hours long. Show the finishing time on the blank clock?

Start time

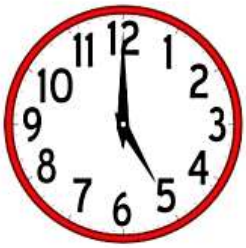

Finishing time

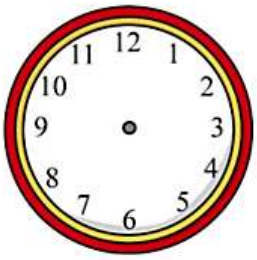